


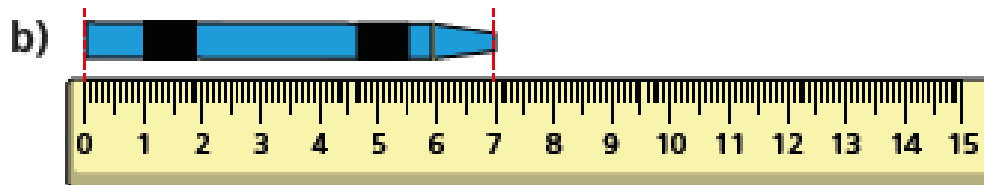
27th January 2021

We are learning to use standard units to measure the length or height of different objects.


How long is each object?



The pencil is cm long.



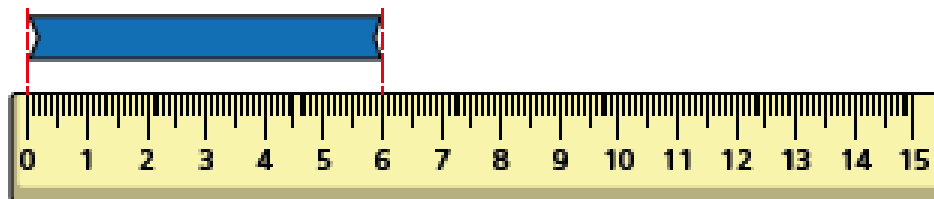
The crayon is cm long.



The brick is cm long.


Lets compare the length of two ribbons.

a) How long is the blue ribbon?



The blue ribbon is cm long.

b) How long is the red ribbon?



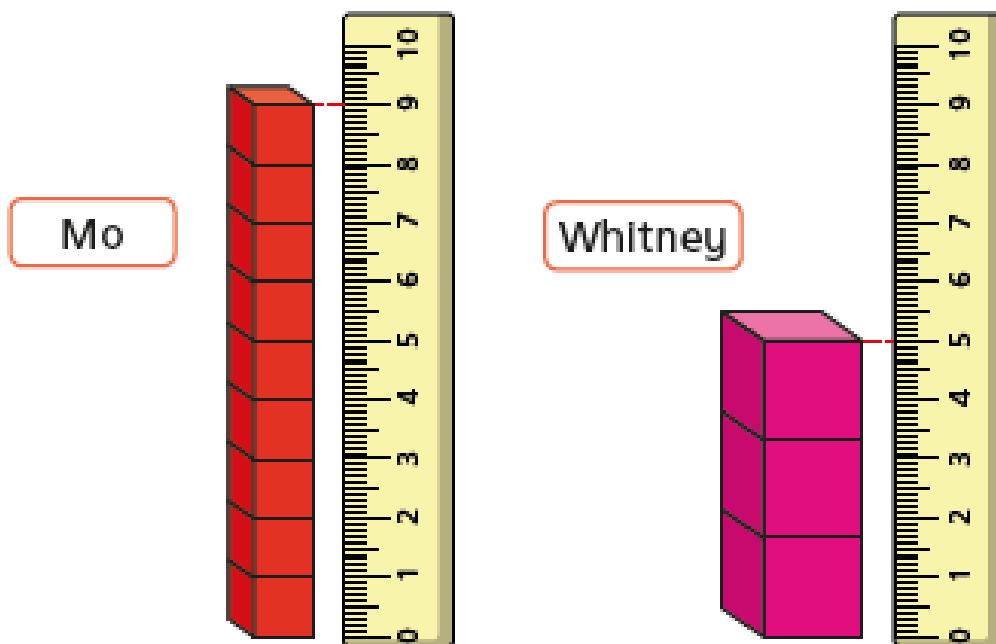
The red ribbon is cm long.

c) Which piece of ribbon is longer?

The _____ ribbon is longer.

Challenge

Mo, Whitney and Eva are building towers.




a) How tall is Mo's tower?

Mo's tower is cm tall.

b) How tall is Whitney's tower?

Whitney's tower is cm tall.

c)



My tower is taller than Whitney's, but shorter than Mo's.

How long could Eva's tower be? cm

Is there more than one answer?