Mental Calculations

Watch the video: 'Mental Calculations'

You will need to click on the link below to access the video.
https://whiterosemaths.com/homelearning/year-6/week-7-number-addition-subtraction-multiplication-division/
Once you have watched the video, please choose your starting question and then complete as many as you can in 40 minutes.

© White Rose Maths 2020

Mental calculations

1

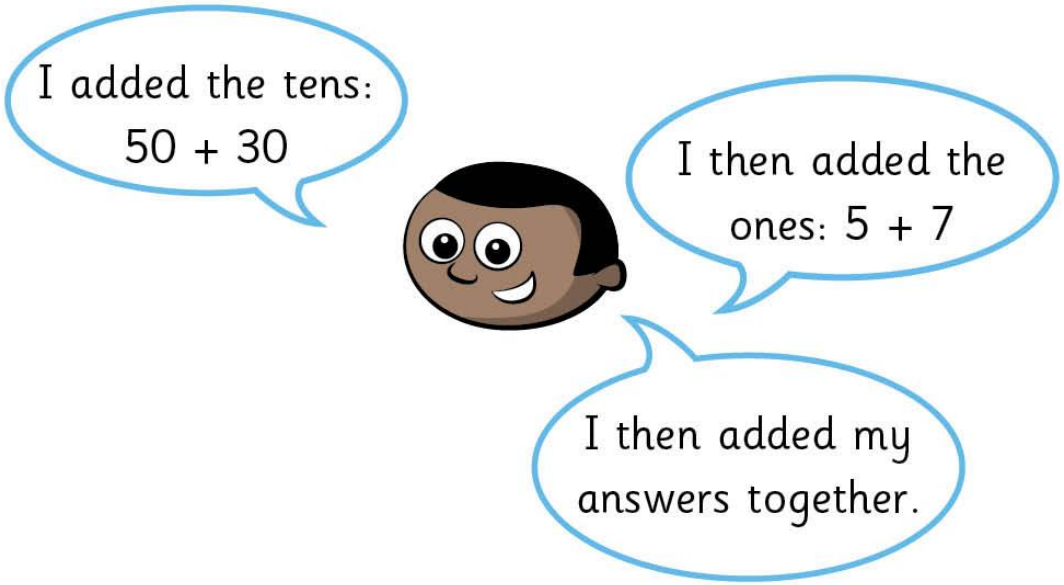

Mo is mentally working out 57 + 35

a) Use Mo's method to work out 57 + 35 mentally.

© White Rose Maths 2020

1 **b)** Eva started by adding 57 and 30

What do you think Eva did next?

_____

_____

c) Work out the additions mentally. Write your answers.

25 + 48 = ☐

250 + 480 = ☐

62 + 55 = ☐

620 + 550 = ☐

260 + 250 + 240 = ☐

© White Rose Maths 2020

2 Whitney and Amir are working out 19 + 29 + 39

Talk about each method, and explore how they work.

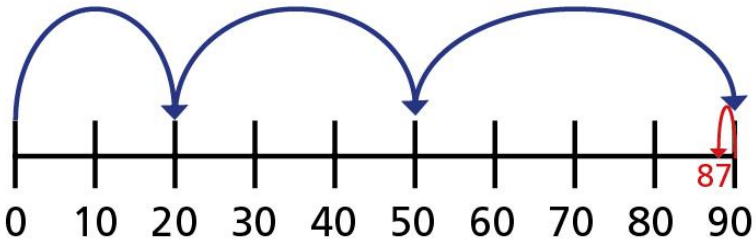

Whitney's method

Amir's method

		1	9	
		2	9	
	+	3	9	
		8	7	
		2		

Which method do you think is most efficient? Why?

_____

_____

© White Rose Maths 2019

3 Use Whitney or Amir's method to solve the problems.

a) 49p + 79p = ☐

b) 99 cm × 5 = ☐

c) £10 – £5.99 = ☐

d) 2 l – 199 ml – 399 ml = ☐

© White Rose Maths 2019

4 **a)** Explain how you could work out this subtraction mentally.

750 – 230

b) Explain how you could work out this subtraction mentally.

750 – 280

© White Rose Maths 2020

4 **c)** Work out the subtractions mentally. Write your answers.

89 – 35 = ☐

80 – 25 = ☐

82 – 45 = ☐

890 – 350 = ☐

800 – 250 = ☐

820 – 450 = ☐

© White Rose Maths 2020

5

Cars for sale: price list	
Car A	£2,750
Car B	£19,500
Car C	£24,999
Car D	£45,000

a) What is the total price of all four cars?

© White Rose Maths 2020

5 **b)** What is the difference between the most expensive and the least expensive cars?

© White Rose Maths 2019

6 Work out the following multiplications mentally. Write your answers.

a) $10 \times 8 = \square$

$20 \times 8 = \square$

$40 \times 8 = \square$

b) $18 \times 10 = \square$

$18 \times 20 = \square$

$18 \times 200 = \square$

c) $18 \times 5 = \square$

$34 \times 5 = \square$

$5 \times 430 = \square$

d) $21 \times 6 = \square$

$7 \times 32 = \square$

$\square = 84 \times 4$

Did you use the same method as your partner?

© White Rose Maths 2020

7 Choose the best method to solve each calculation.

Show your workings.

a) $2 \times 19 \times 5 =$ ☐

b) $4 \times 23 \times 5 =$ ☐

c) $25 \times 9 \times 3 \times 4 =$ ☐

d) $10 \times 250 \times 1.7 \times 8 =$ ☐

© White Rose Maths 2019